A lezione di MATEMATICA con

Pinocchio™ and friends

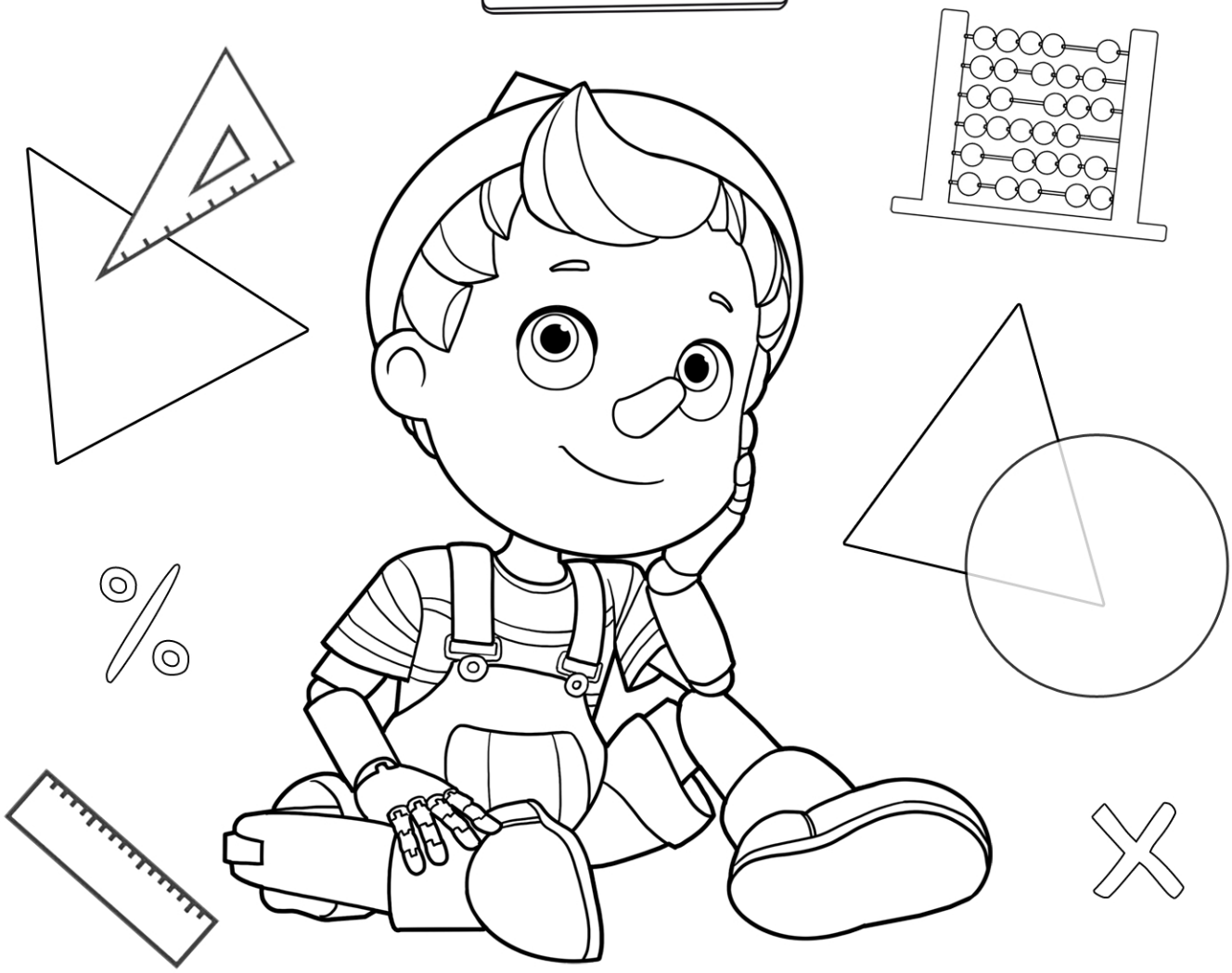

Pinocchio and Friends™© 2022 Rainbow S.p.A. Tutti i diritti riservati.

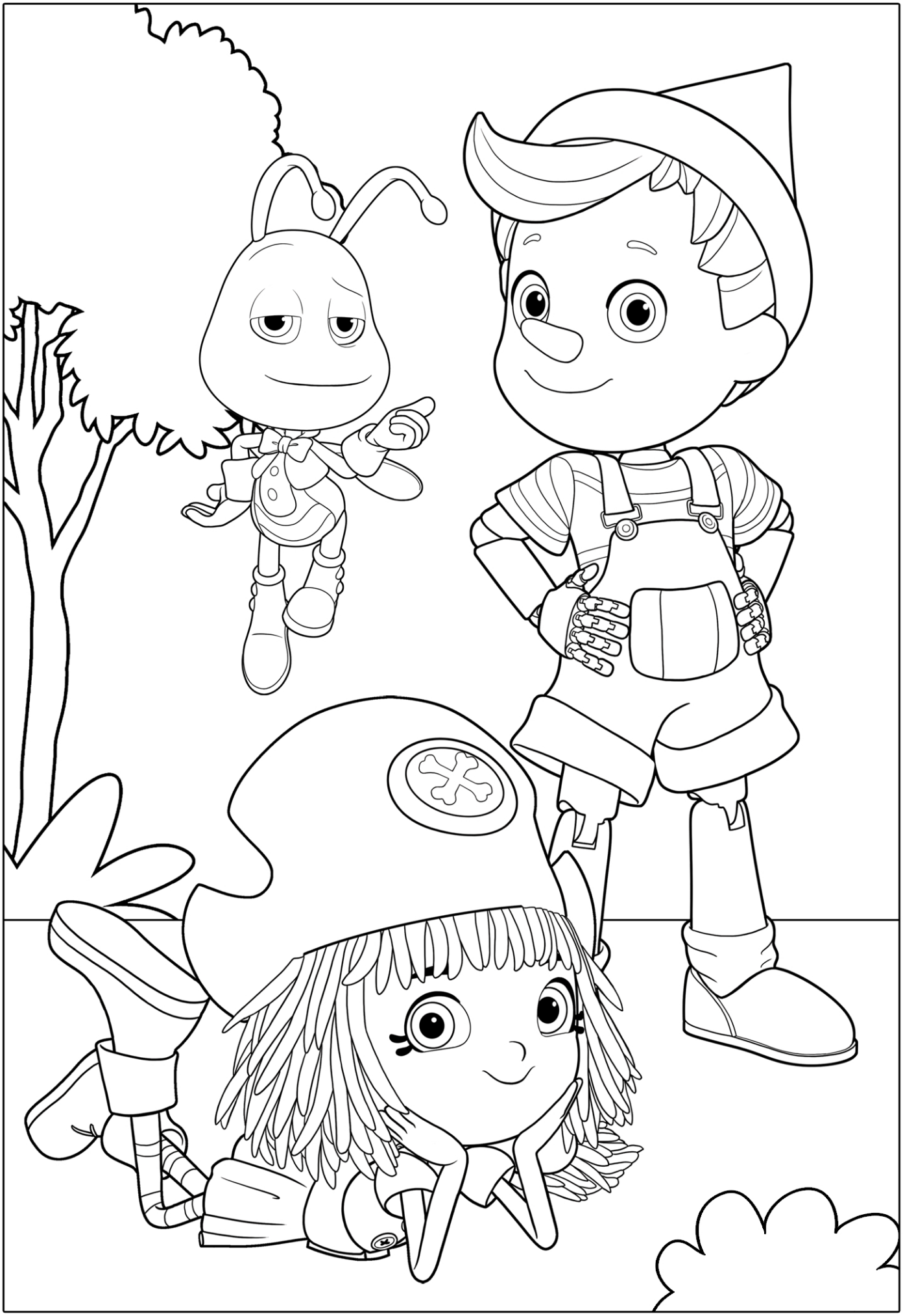

Pinocchio and Friends™© 2022 Rainbow S.p.A. Tutti i diritti riservati.

AIUTA PINOCCHIO A RAGGIUNGERE L'AQUILONE

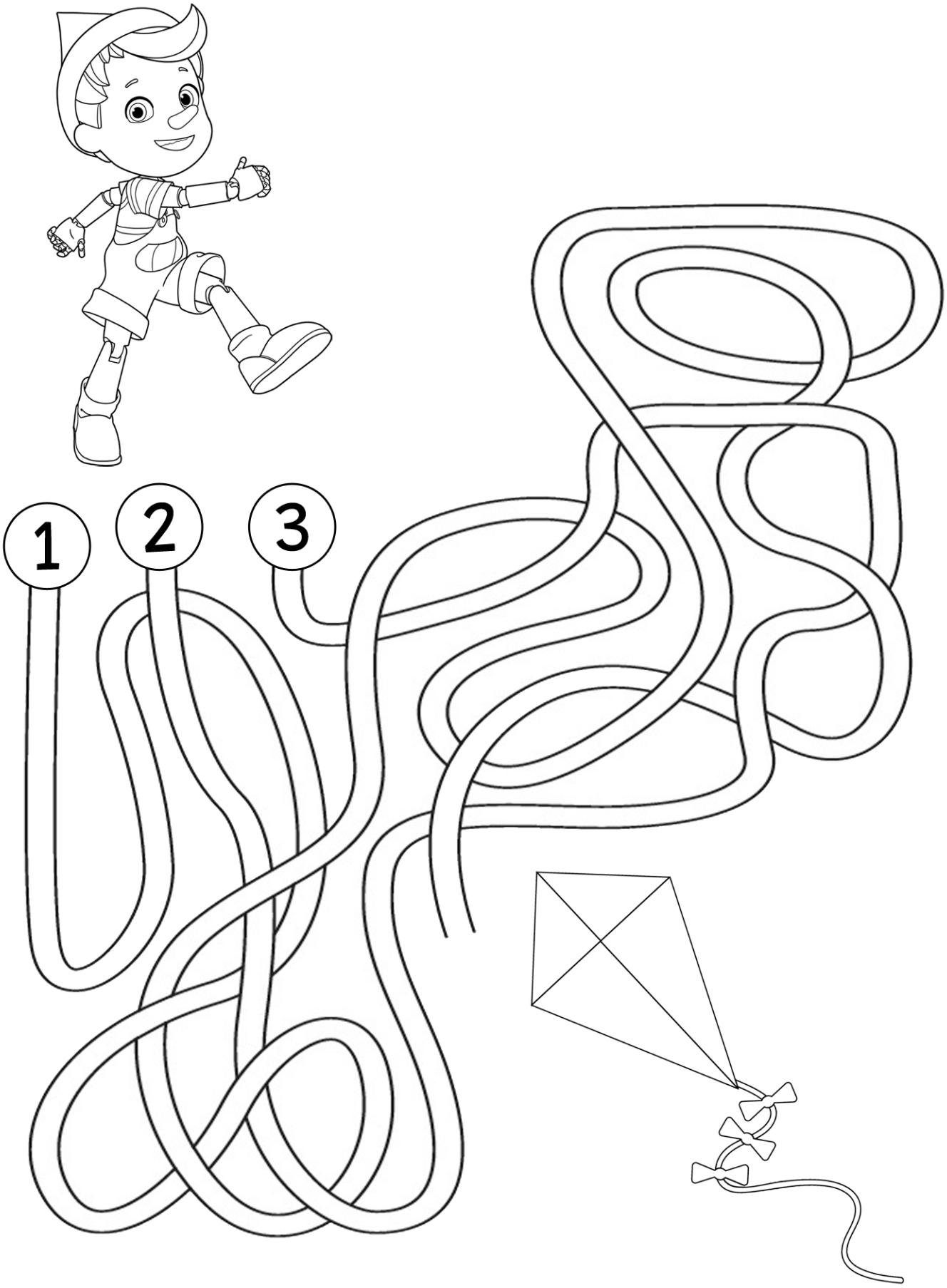

Pinocchio and Friends™© 2022 Rainbow S.p.A. Tutti i diritti riservati.

CONTA, SOMMA E SCRIVI IL RISULTATO

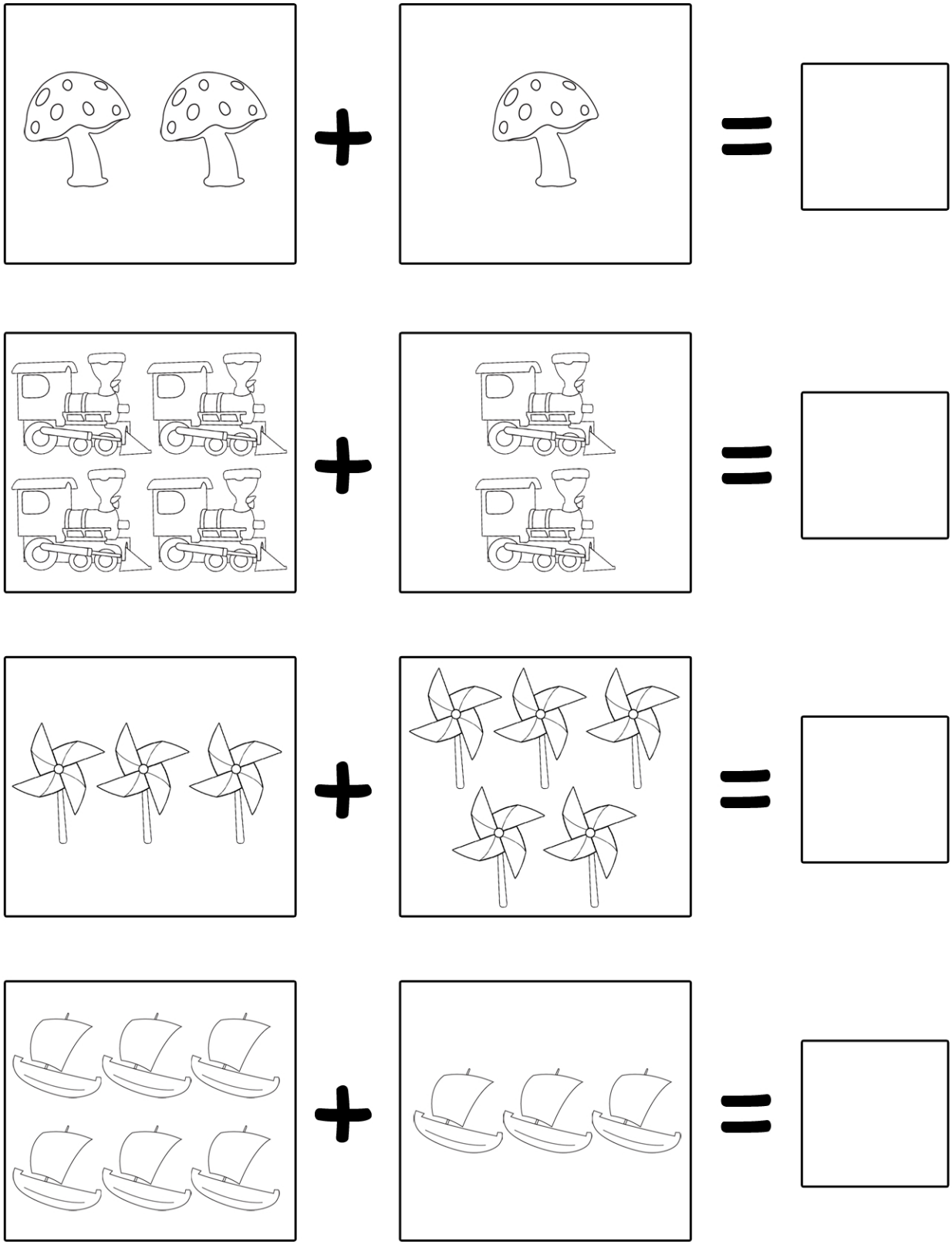

Pinocchio and Friends™© 2022 Rainbow S.p.A. Tutti i diritti riservati.

CONTA E COLORA

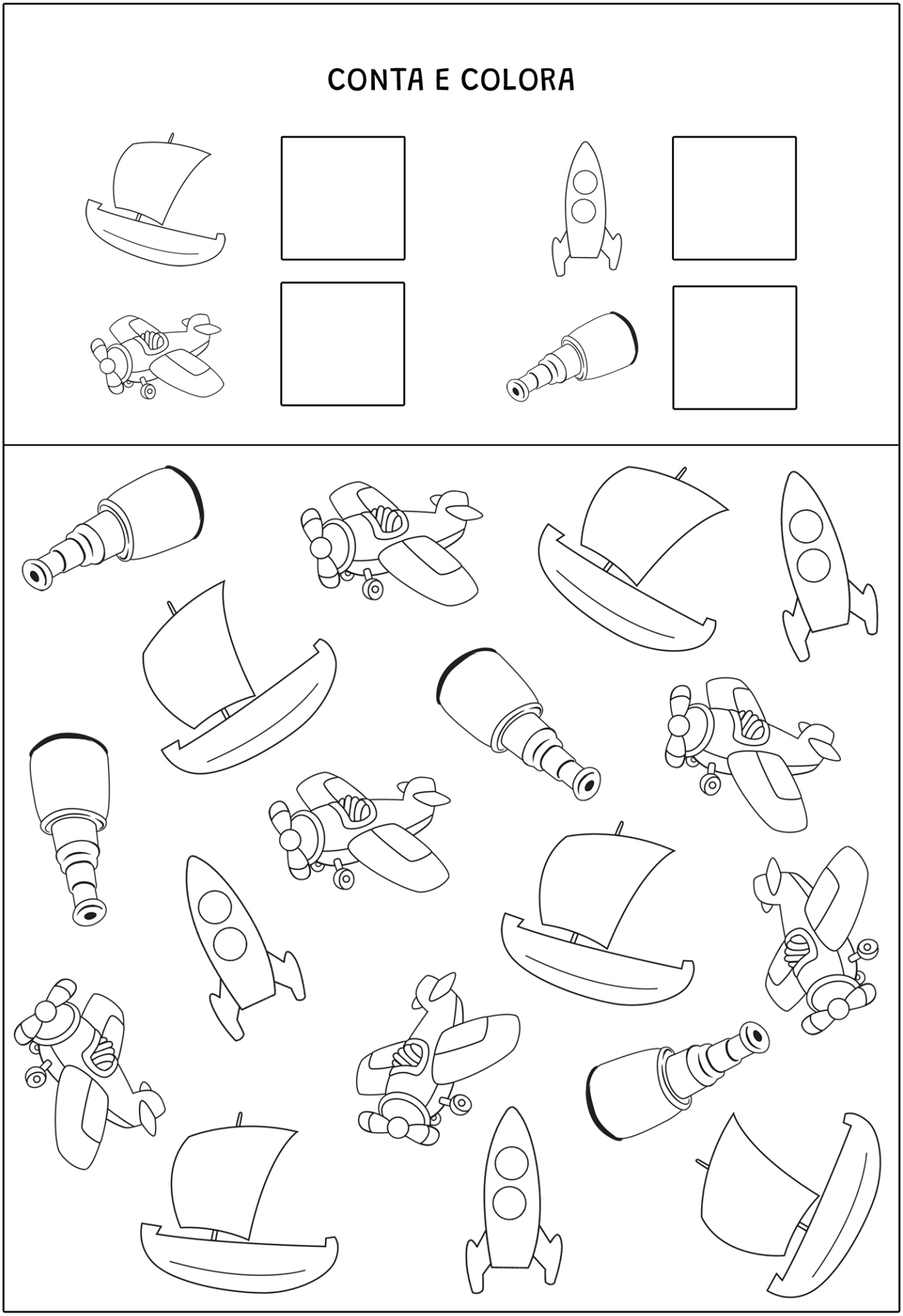

Pinocchio and Friends™© 2022 Rainbow S.p.A. Tutti i diritti riservati.

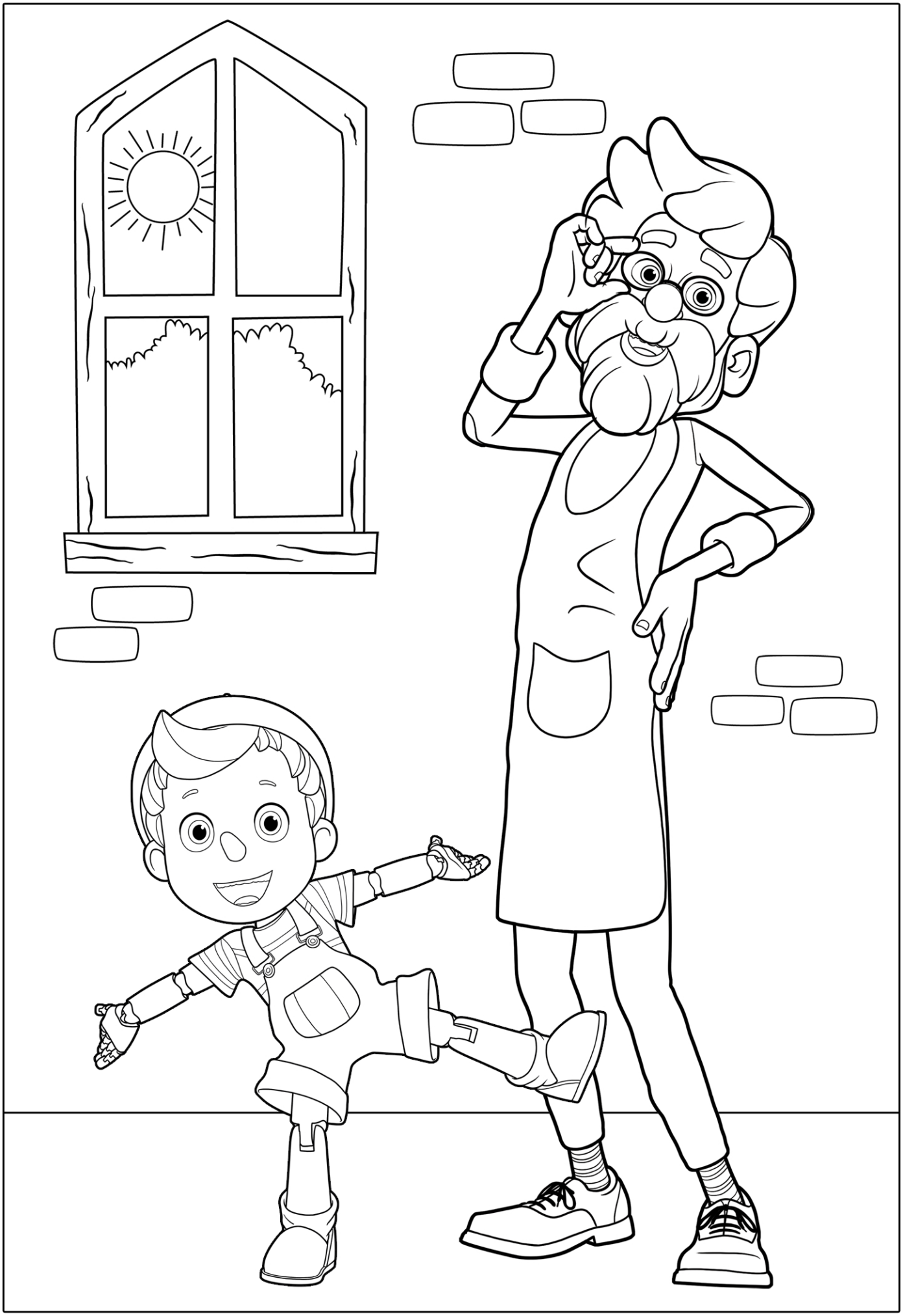

Pinocchio and Friends™© 2022 Rainbow S.p.A. Tutti i diritti riservati.

COMPLETA OGNI RIQUADRO CON IL SIMBOLO MANCANTE

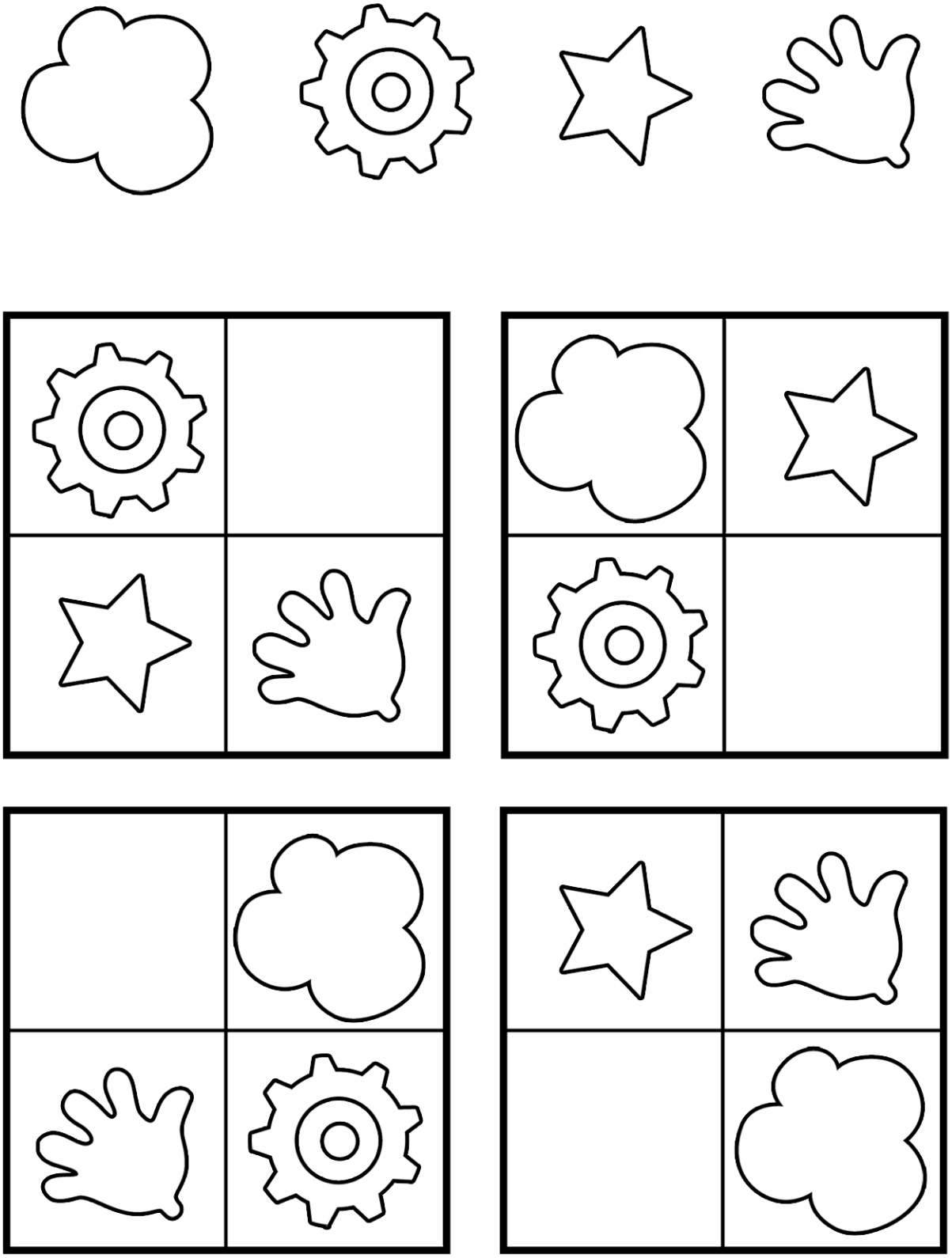

Pinocchio and Friends™© 2022 Rainbow S.p.A. Tutti i diritti riservati.

COLORA TANTI DISEGNI QUANTI INDICATI DAI NUMERI

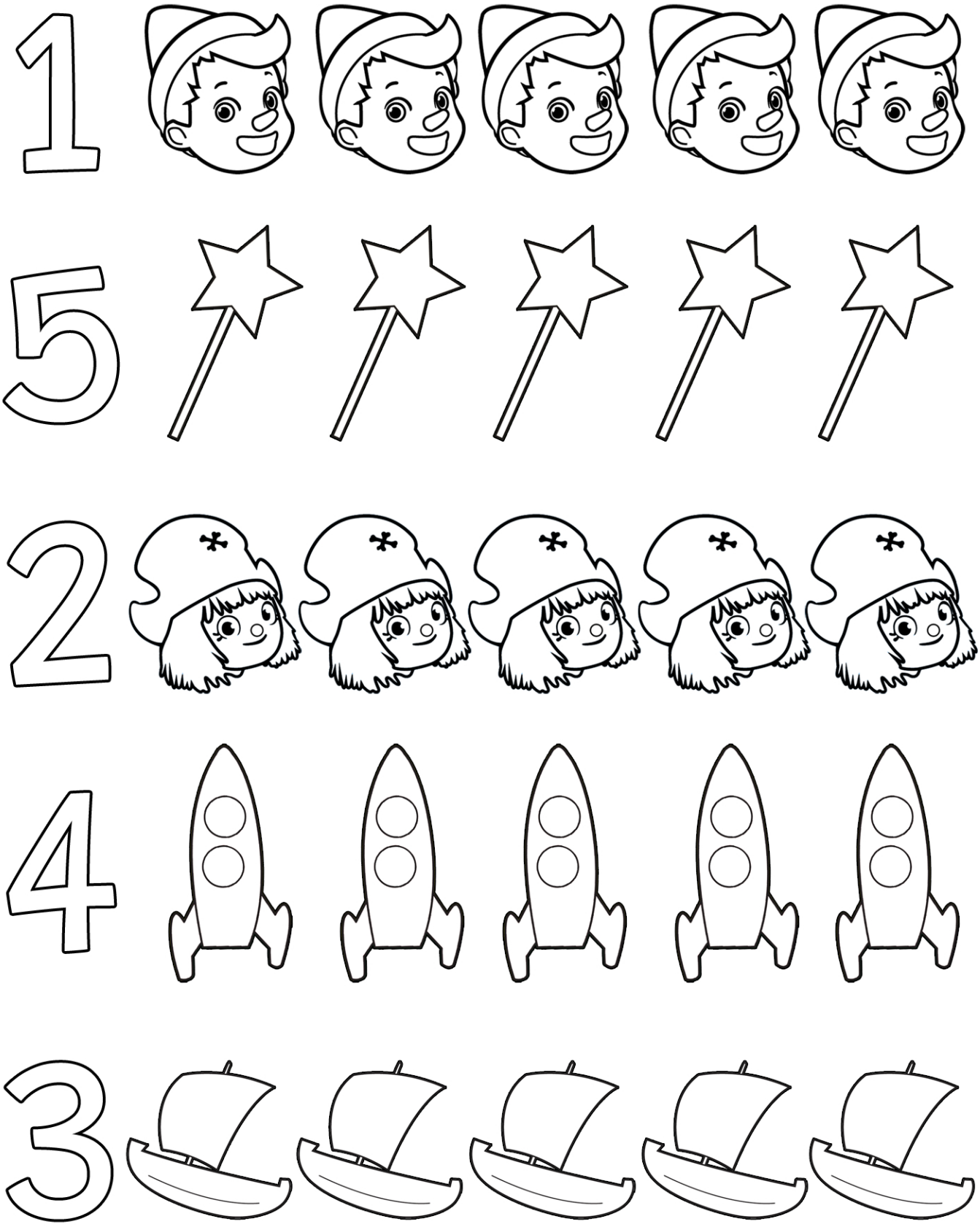

Pinocchio and Friends™© 2022 Rainbow S.p.A. Tutti i diritti riservati.

CONTA I FIOCCHI E COLORA IL NUMERO GIUSTO

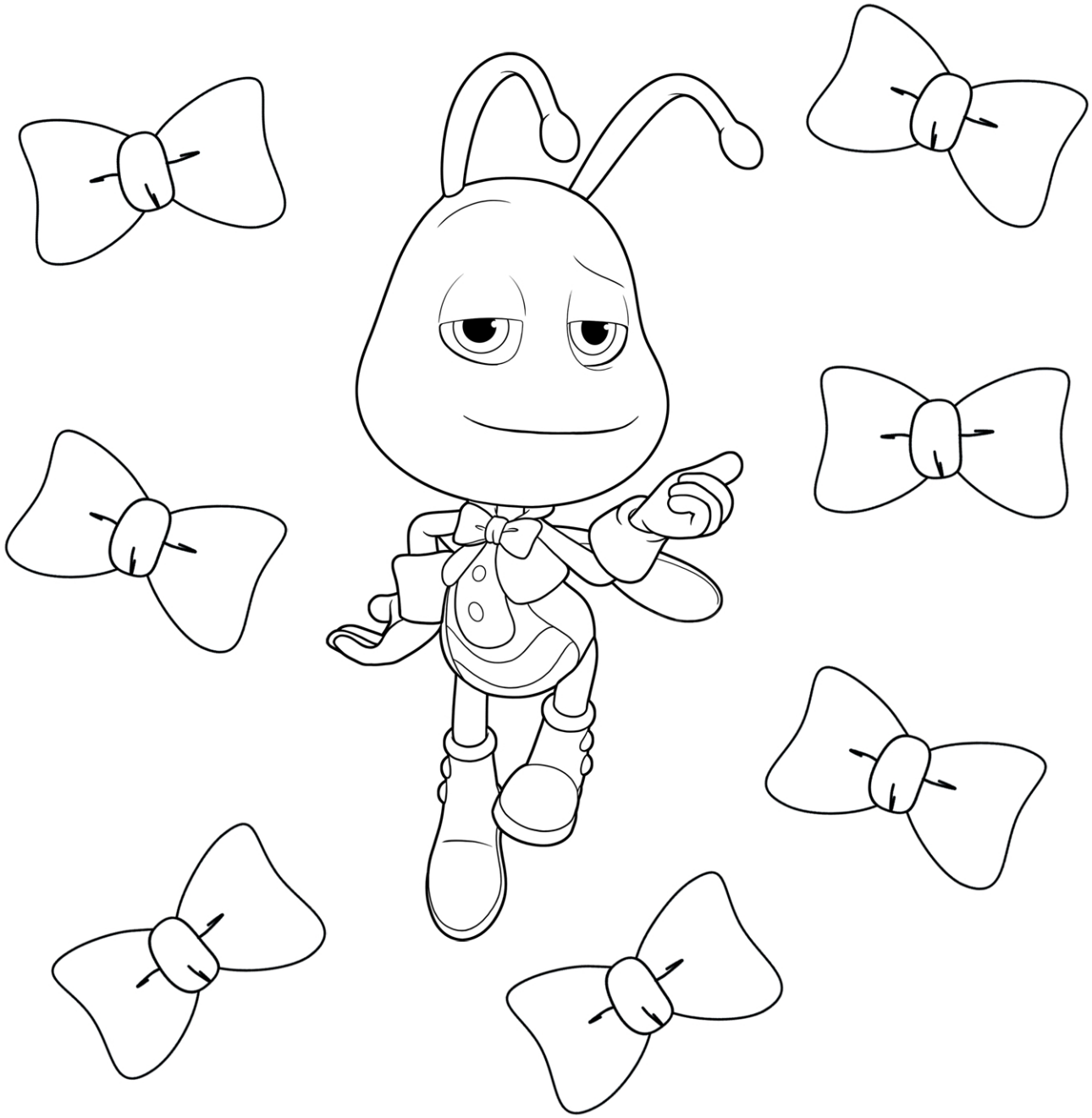

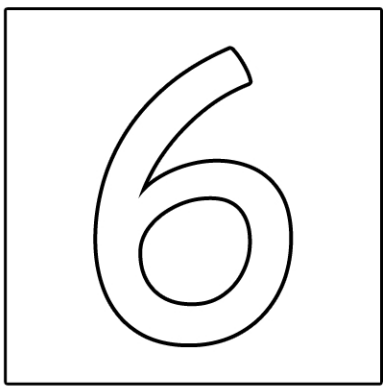

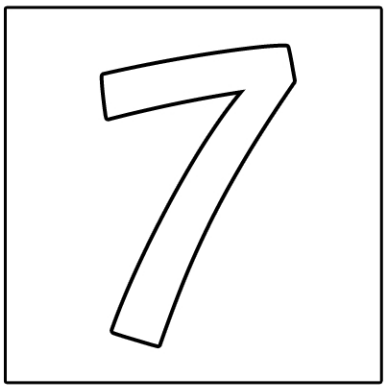

Pinocchio and Friends™© 2022 Rainbow S.p.A. Tutti i diritti riservati.

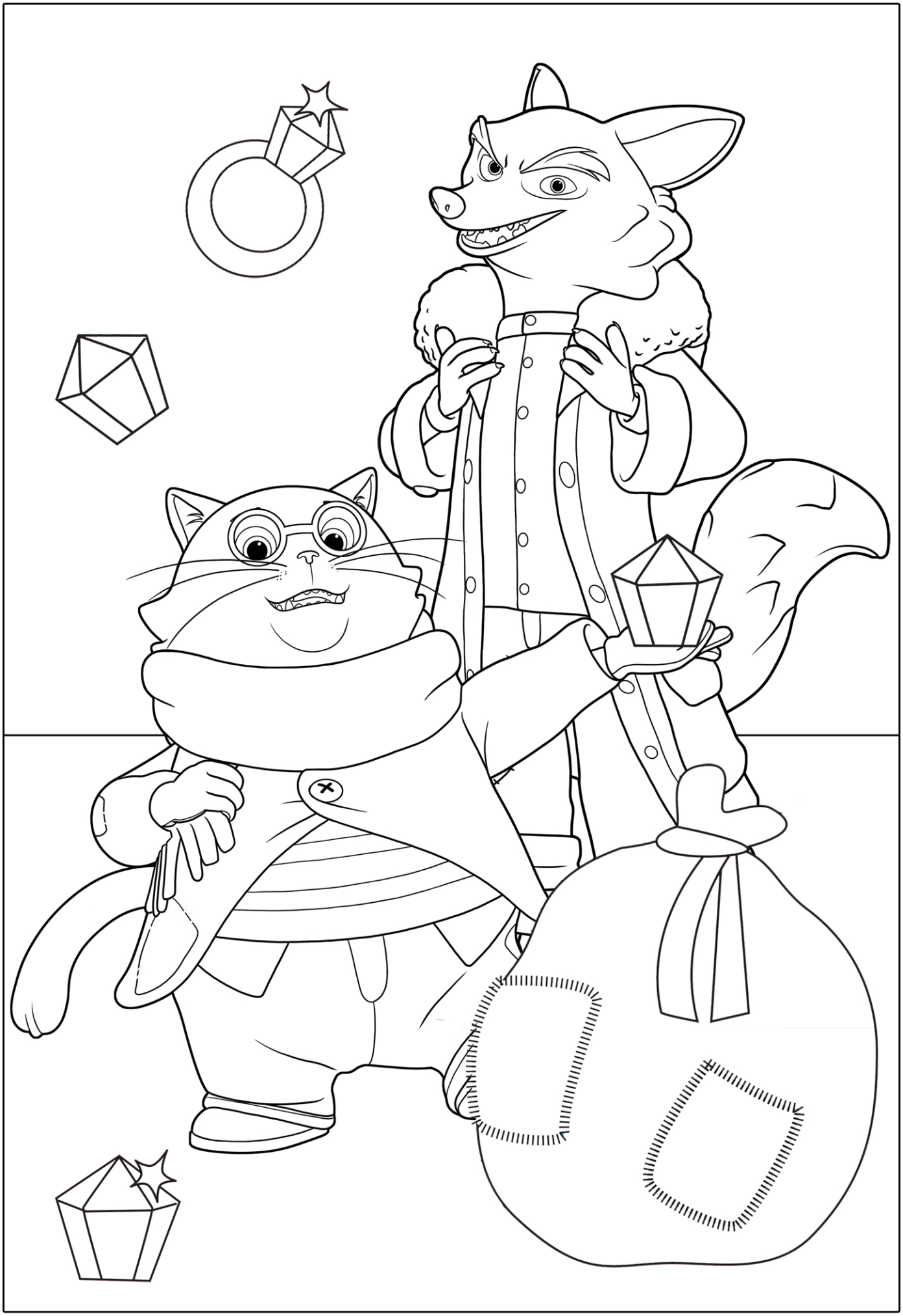

Pinocchio and Friends™© 2022 Rainbow S.p.A. Tutti i diritti riservati.